Arbeitsblatt

26.02.2015

Kostenlos auf dw-aufgaben.de

Aufgaben-Quickname: 7758

Aufgabe 1

Miss die Länge der Strecke auf einen Millimeter genau.

a)

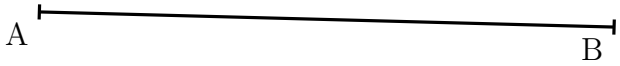

b)

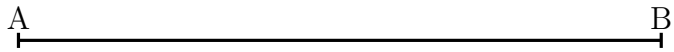

c)

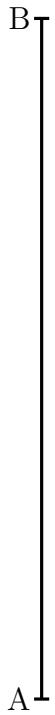

d)

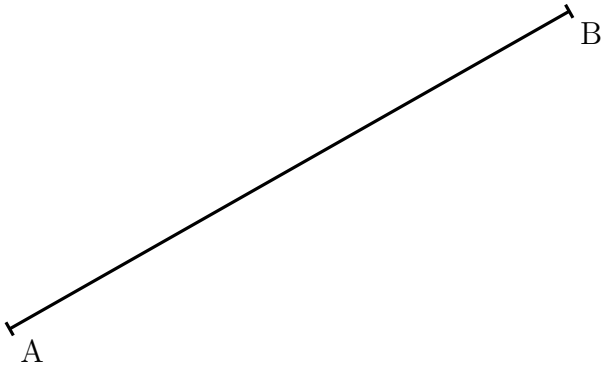

Aufgabe 2

Miss die Länge der Strecke auf einen Millimeter genau.

a)

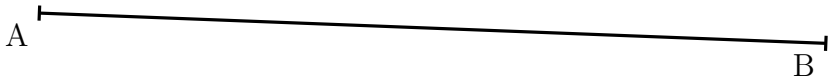

b)

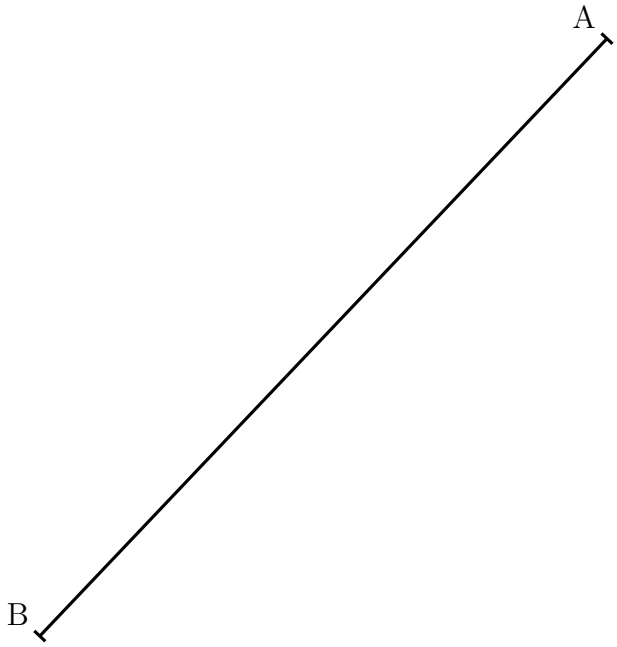

c)

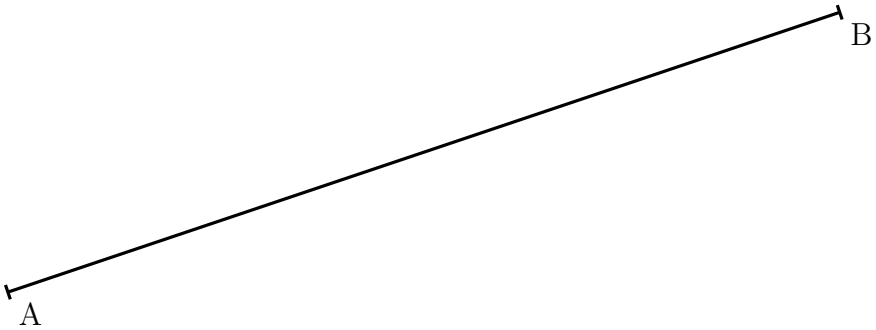

Aufgabe 3

Miss die Länge der Strecke auf einen Millimeter genau.

a)

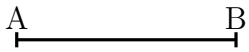

b)

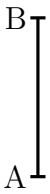

c)

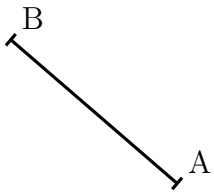

d)

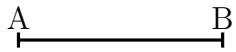

e)

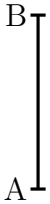

f)

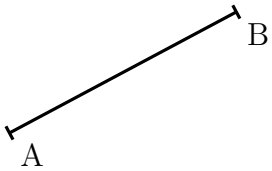

Aufgabe 4

Miss die Länge der Strecke auf einen Millimeter genau.

a) 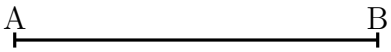

b) 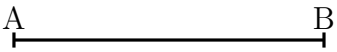

c) 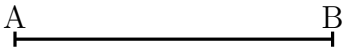

d) 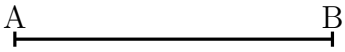

e) 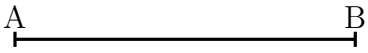

f) 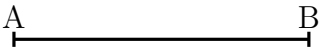

Viel Erfolg!